CIRCLES

14

Q1. State whether the following statements are true or false:

a. All chords of a circle are of equal length. _____

b. A semicircle is an arc of a circle. _____

c. Diameter is the longest chord. _____

d. A secant touches the circle only at one point. _____

Q2.

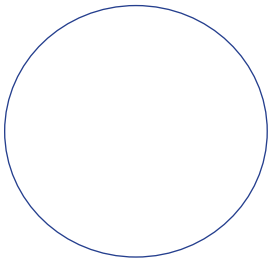

A circle with centre O is given below. Mark the following in the circle:

a. A point P in its interior

b. A chord XY

c. A diameter AB

d. A semi circle ACB

Q3. Find the diameter of the circles whose radius is 5.5 cm.

Answer: _____

Q4. A circle with centre A has radius 7 cm. Determine the position of point X (interior, exterior or on the boundary) with respect to the circle in the following cases and fill in the blanks:

Case	Position of point X
a. AX = 8.5 cm	_____
b. AX = 5 cm	_____
c. AX =7 cm	_____

Q5. Draw a circle and mark a chord XY on it. Shade the minor segment.

Copyright © 2017 Macmillan Publishers India Private Limited. All rights reserved.

Q6. Draw the maximum number of tangents that can be drawn from a point in the exterior of a circle.

Answer: Maximum number of tangents that can be drawn :_____.

Q7. Rohan drew two concentric circles. The dimensions of the circles are given below. Find out which of them will be the inner circle and outer circle and fill in the blanks.

Circle with diameter 10 cm _____ (Inner/ Outer circle)

Circle with radius 6 cm _____ (Inner/ Outer circle)

Q8.

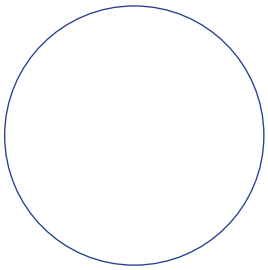

The figure below shows the circular flower bed that Rashi has in her lawn. She wants to plant roses in one quadrant of the flower bed. Shade the area in which she should plant the roses.

Q9. Fill in the blanks:

a. A diameter divides the circle into _____ semi circles.

b. A chord which passes through the centre of a circle is called the ____ of the circle.

c. Any two diameters of a circle will always intersect at the _____.

d. A line segment with its end points on the circle is called the ____ of a circle.

Q10. Draw two diameters in a circle of radius 4 cm. Join the end points of the diameters. What figure did you get on joining the end points?

Answer: _____

Copyright © 2017 Macmillan Publishers India Private Limited. All rights reserved.

ANSWERS

1. a. False, b. True, c. True, d. False

2.

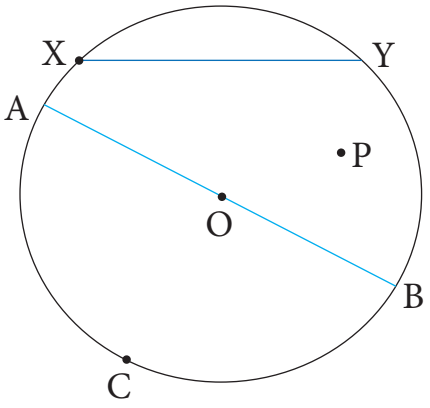

3. 11 cm

4.

Case	Position of point X
a. AX = 8.5 cm	in the exterior
b. AX = 5 cm	in the interior
c. AX =7 cm	on the boundary

5.

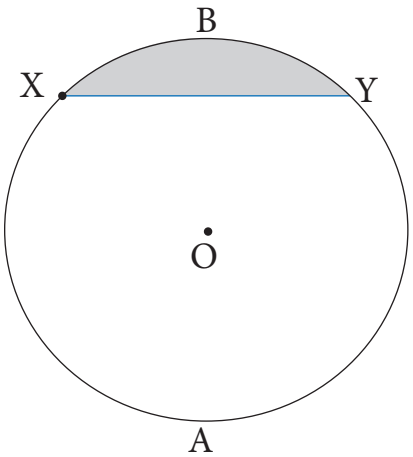

6.

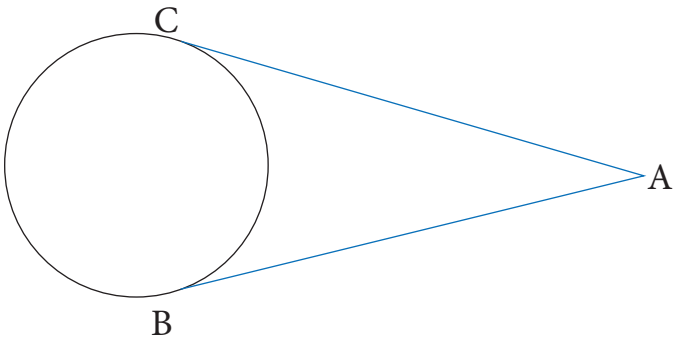

AB and AC are the two tangents.

Maximum number of tangents that can be drawn: 2.

Copyright © 2017 Macmillan Publishers India Private Limited. All rights reserved.

7. Circle with diameter 10 cm — Inner circle
   Circle with radius 6 cm — Outer circle

8. 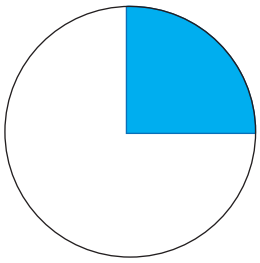

9. a. Two, b. diameter, c. centre, d. chord

10. Rectangle

Copyright © 2017 Macmillan Publishers India Private Limited. All rights reserved.